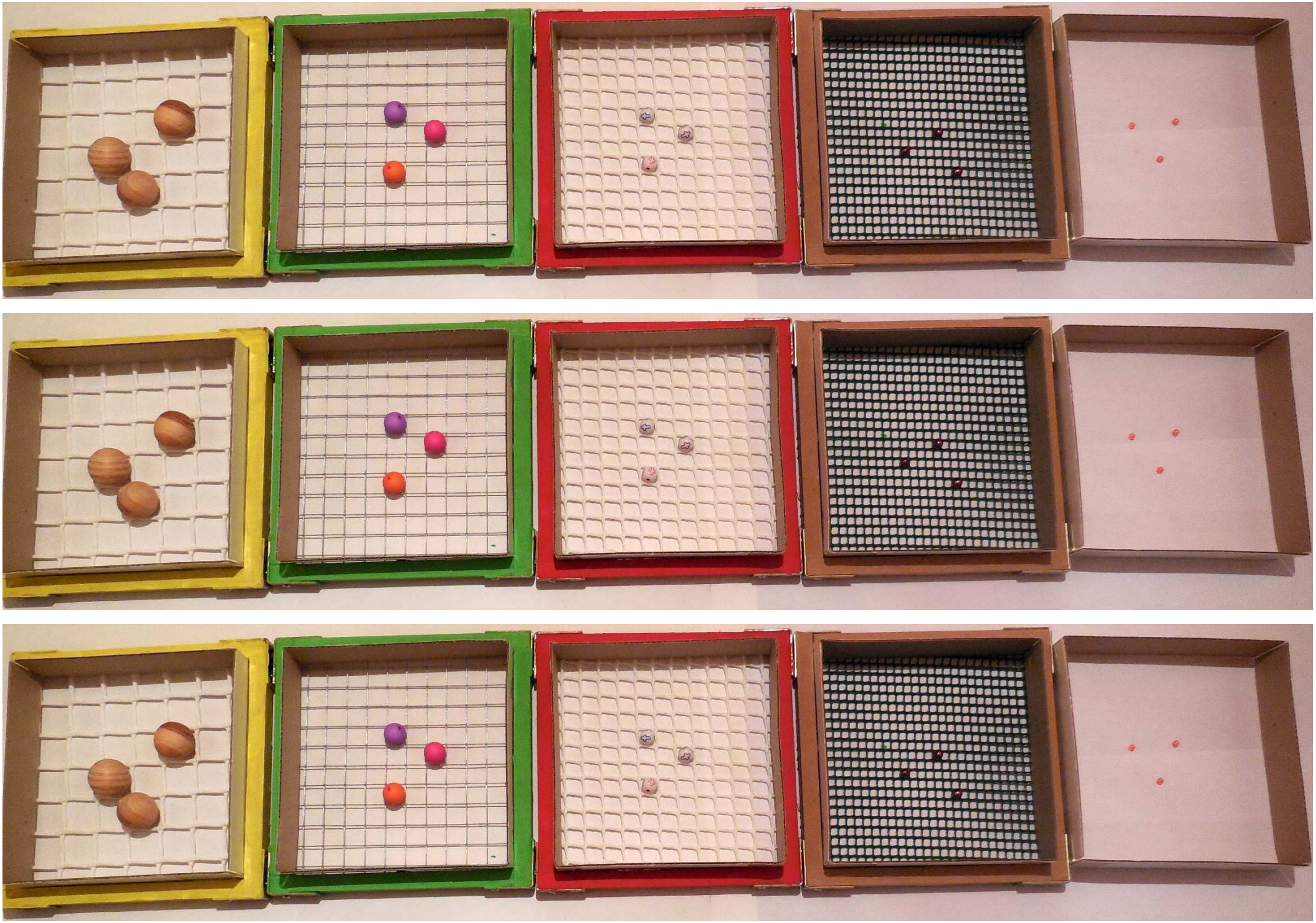

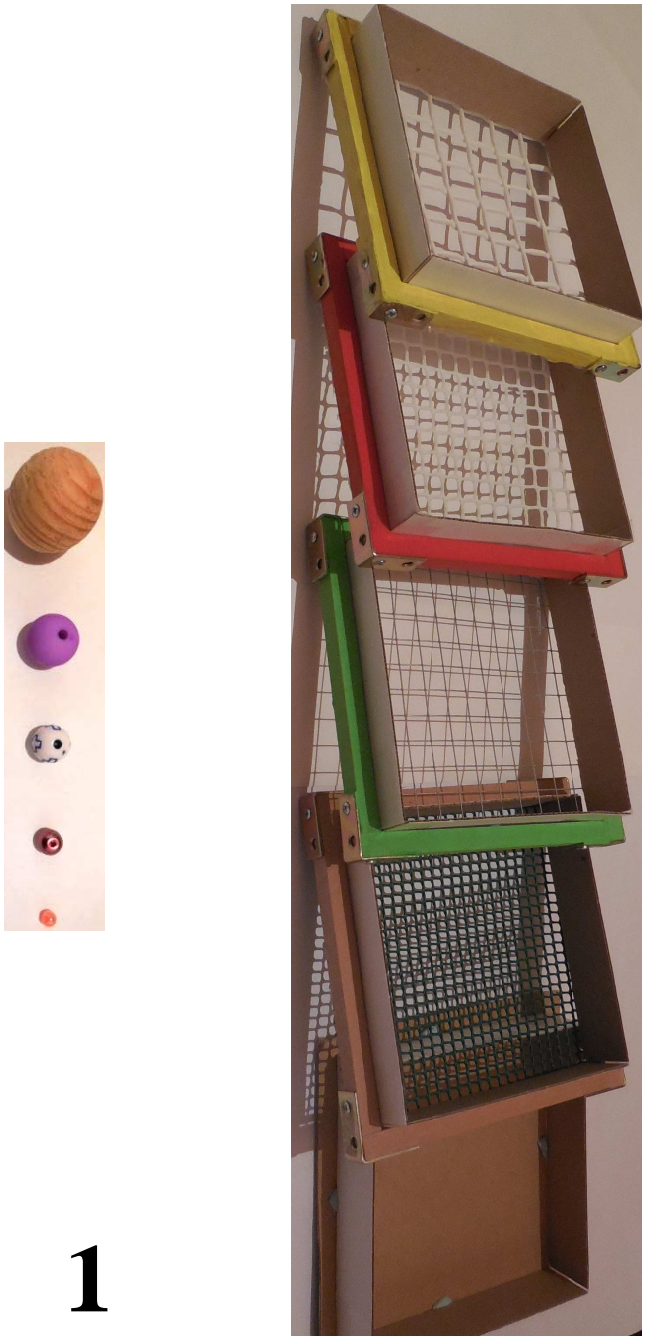

1

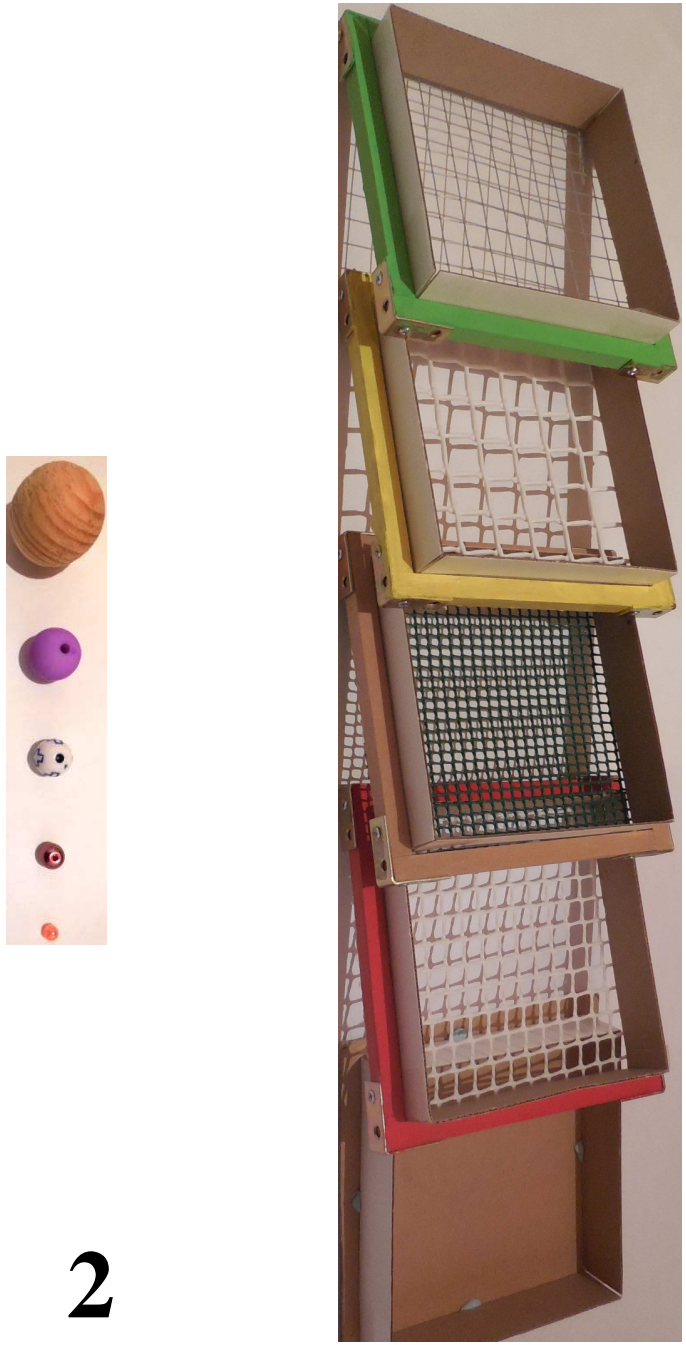

2

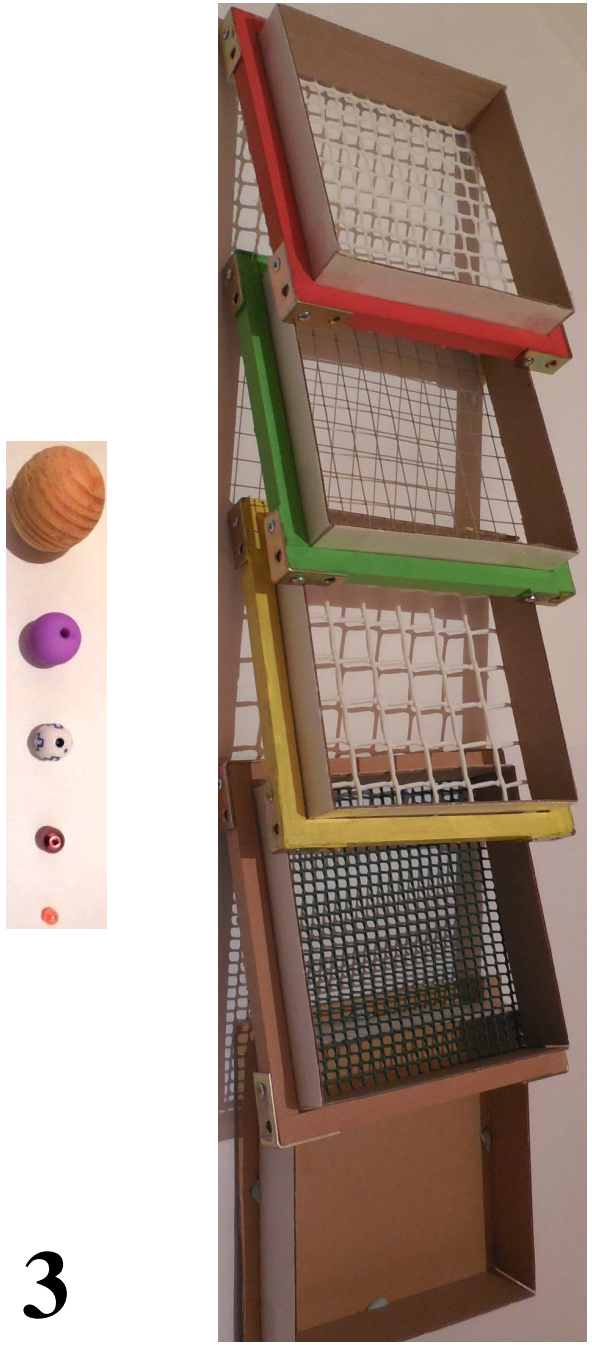

3

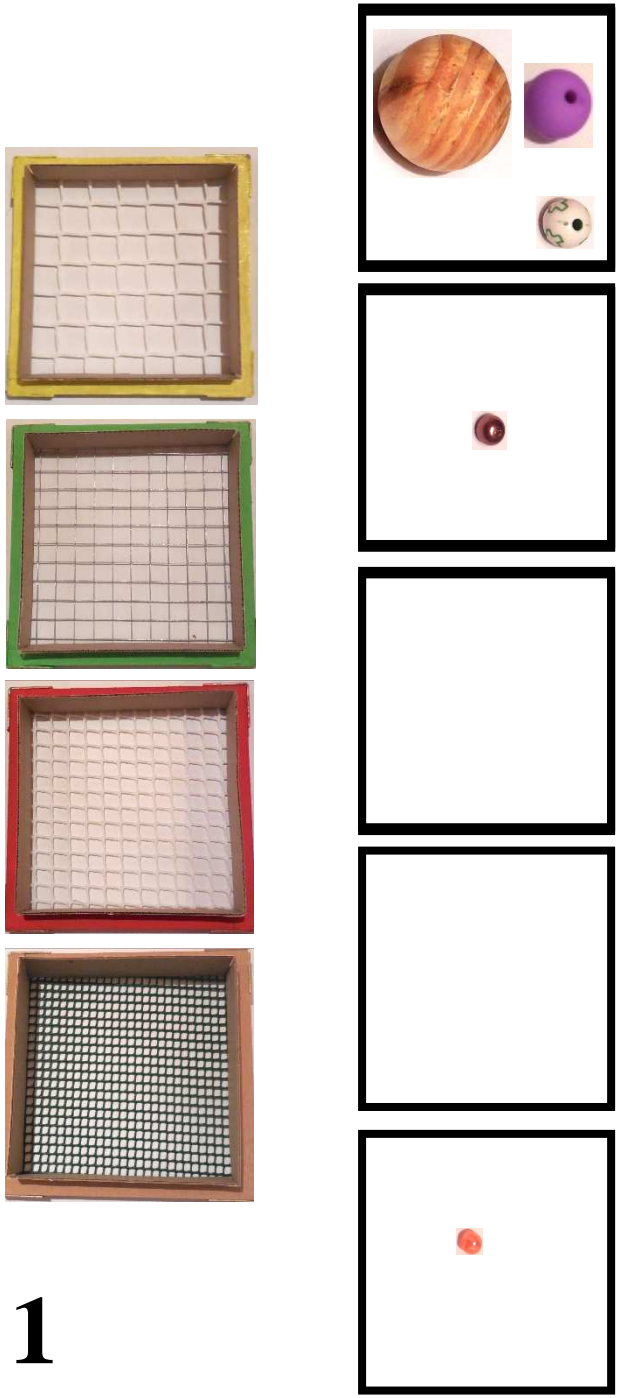

Pour chaque tour, dans quel tamis va-t-on trouver chaque sorte de billes ?

Quel était l'ordre des tamis dans ces 3 tours ?

1

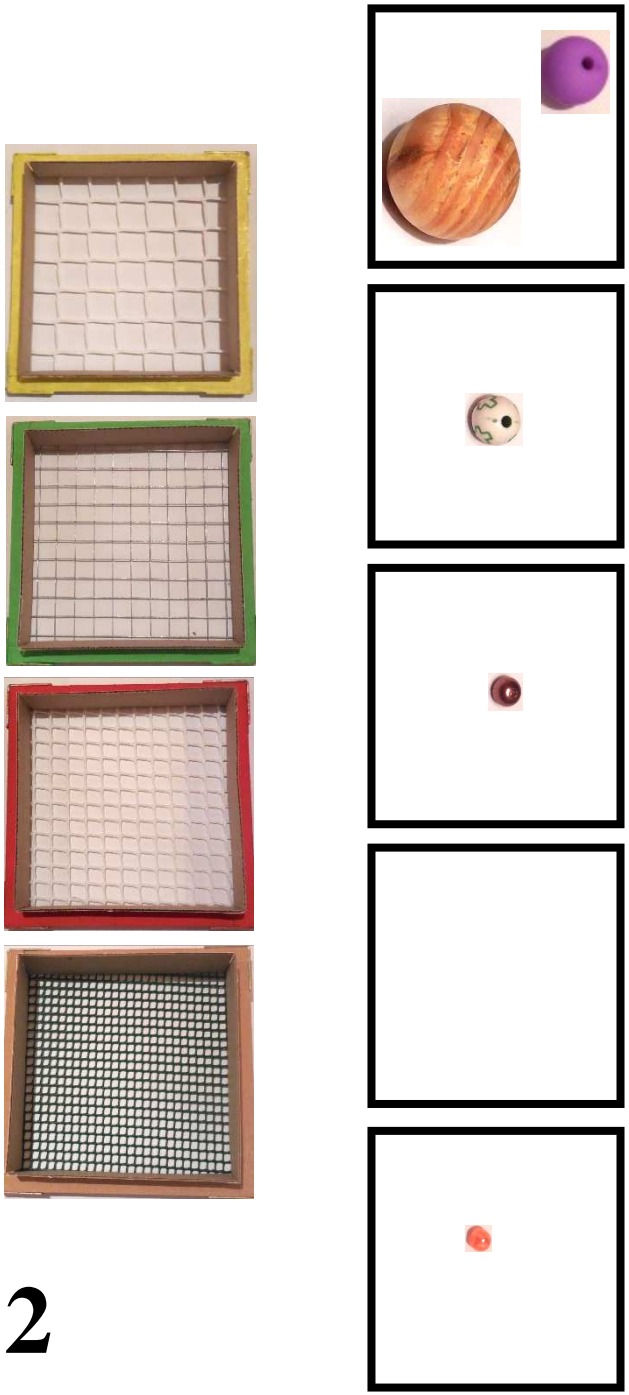

2

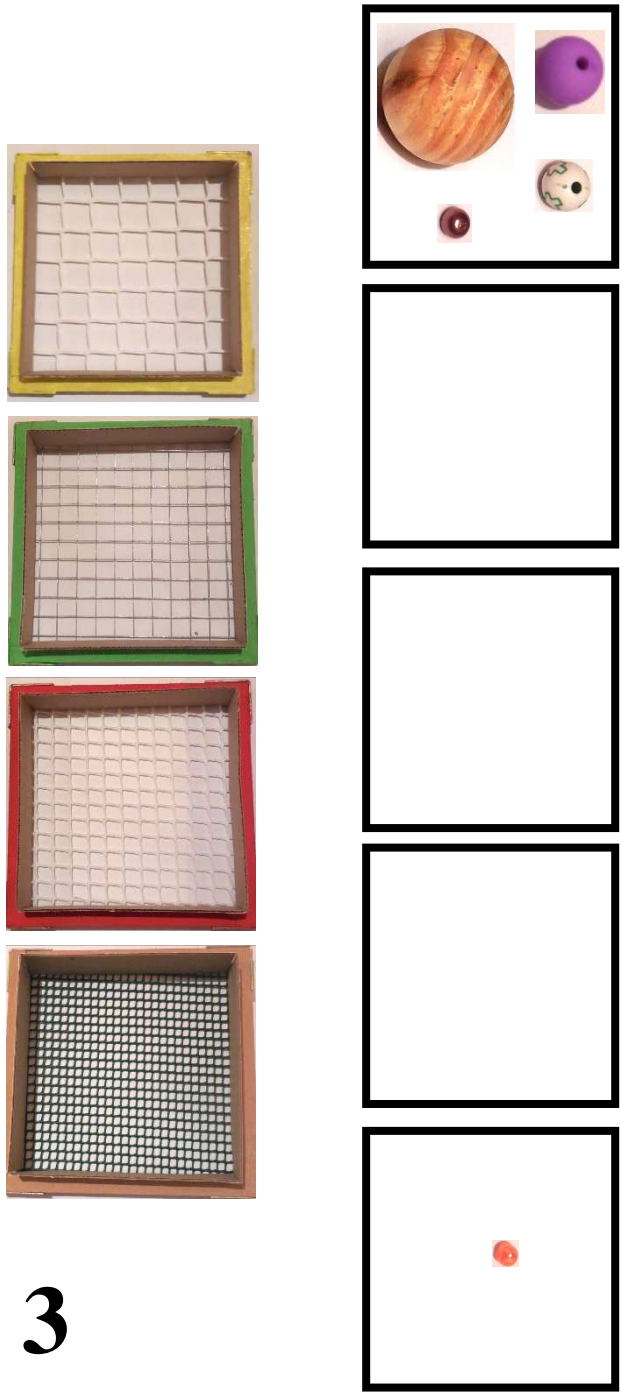

3

Mêmes consignes avec des tours incomplètes

En haut: Quelle répartition ?

En bas: Quels tamis et dans quel ordre ?

1

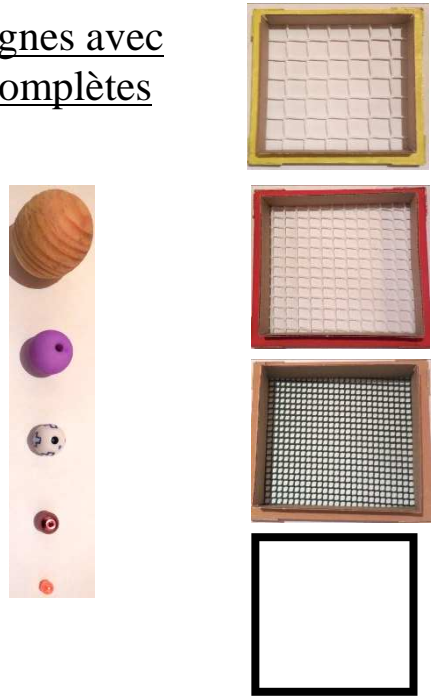

2

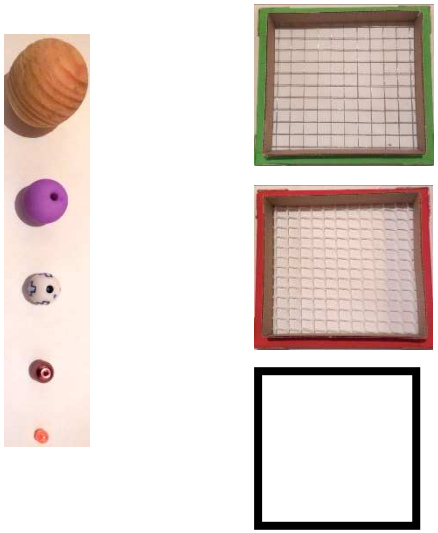

3

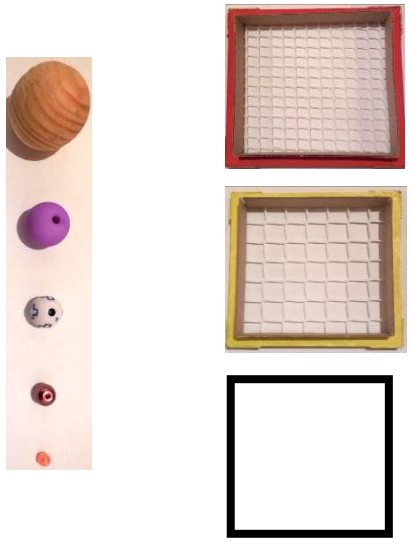

4

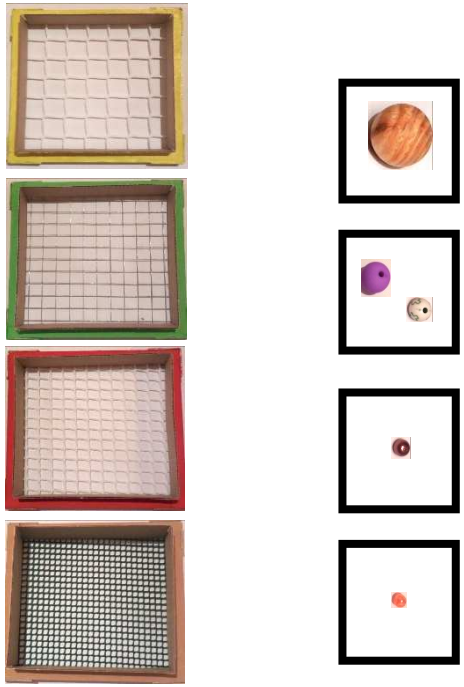

5

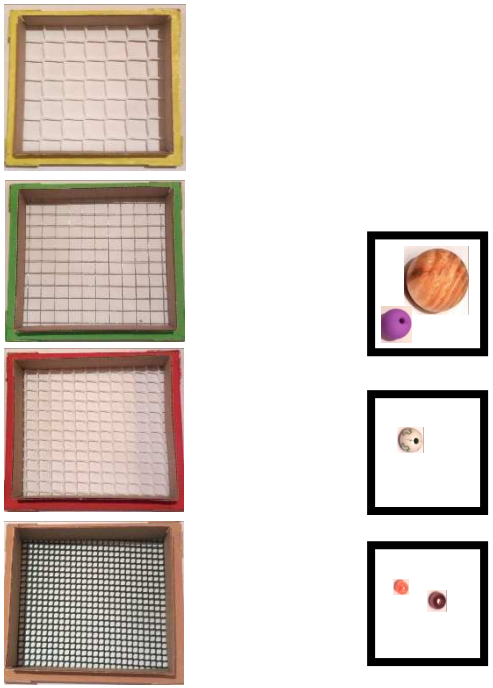

6

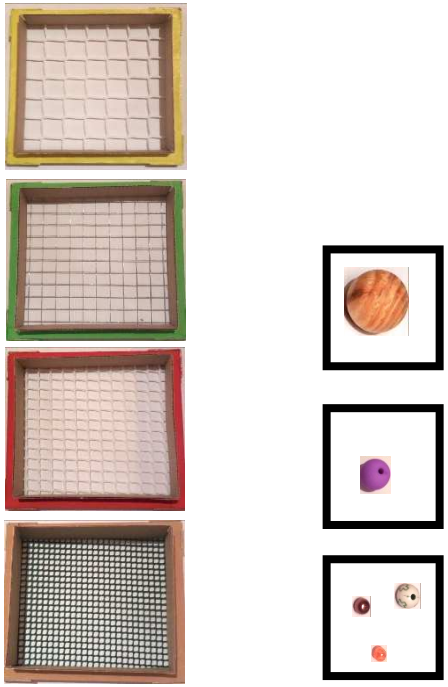

Parmi ces 8 propositions, quelles sont les répartitions possibles avec la tour ?

1

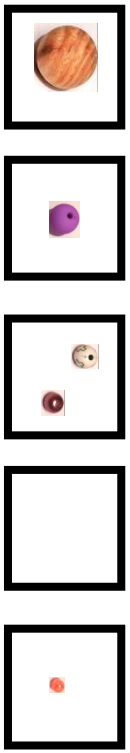

2

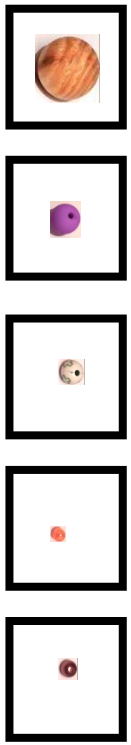

3

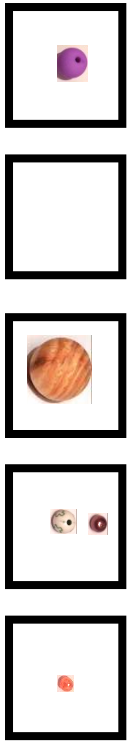

4

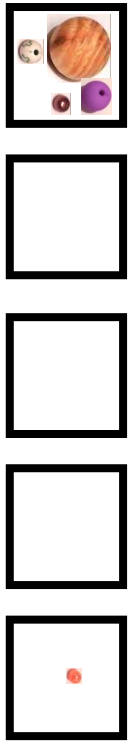

5

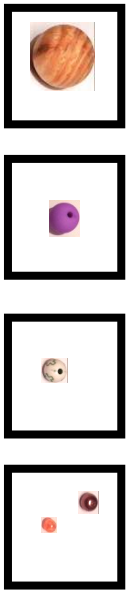

6

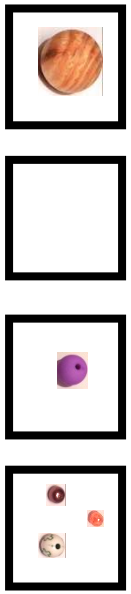

7

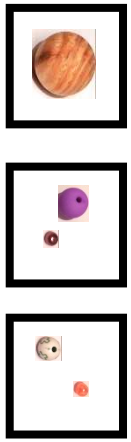

8

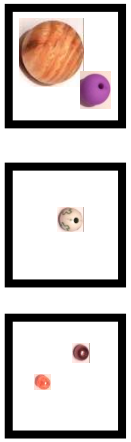